Name: _____

Outside - Inside

What does each block look like on the outside? Draw details to show what the outside of each block looks like.

What does each block look like on the *inside*? Use your x-ray eyes to help you draw an x-ray picture! Draw details to show what the inside of each block looks like.

Single Block

Outside

Inside

Block-of-10

Outside

Inside

Block-of-100

Outside

Inside